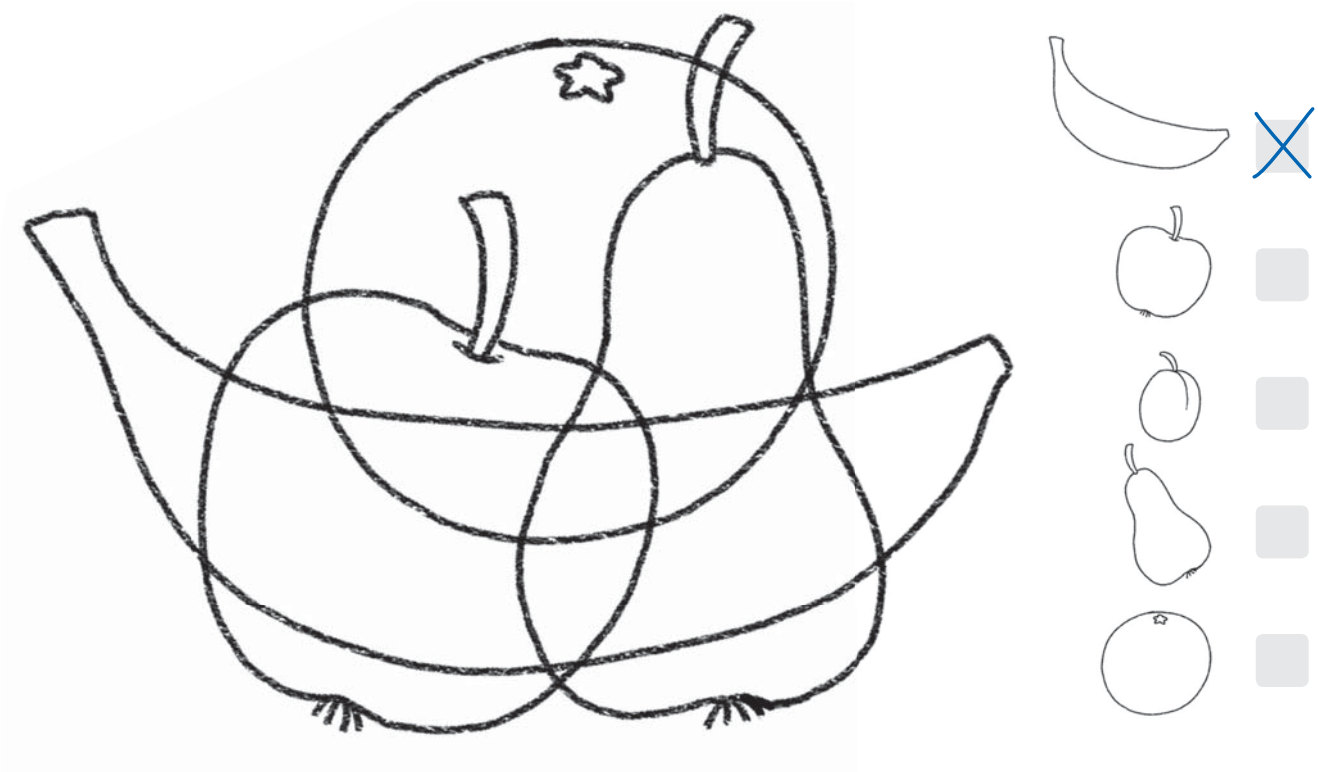

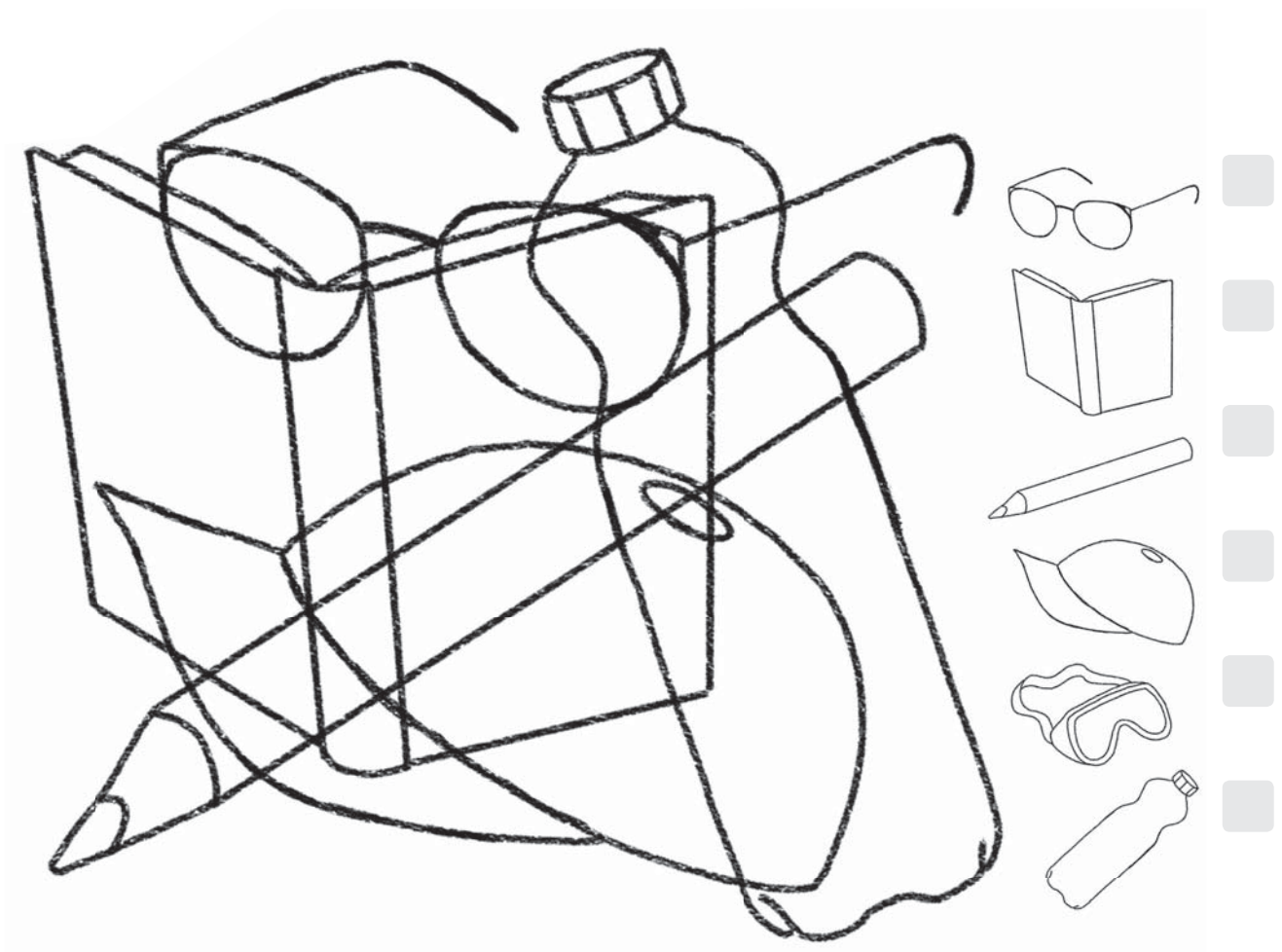

Was siehst du? Kreuze an.

Leseprobe „Das Übungsheft Basiswissen Mathematik 1“ · Bestell-Nr. 1504-52 · © Mildenberger Verlag

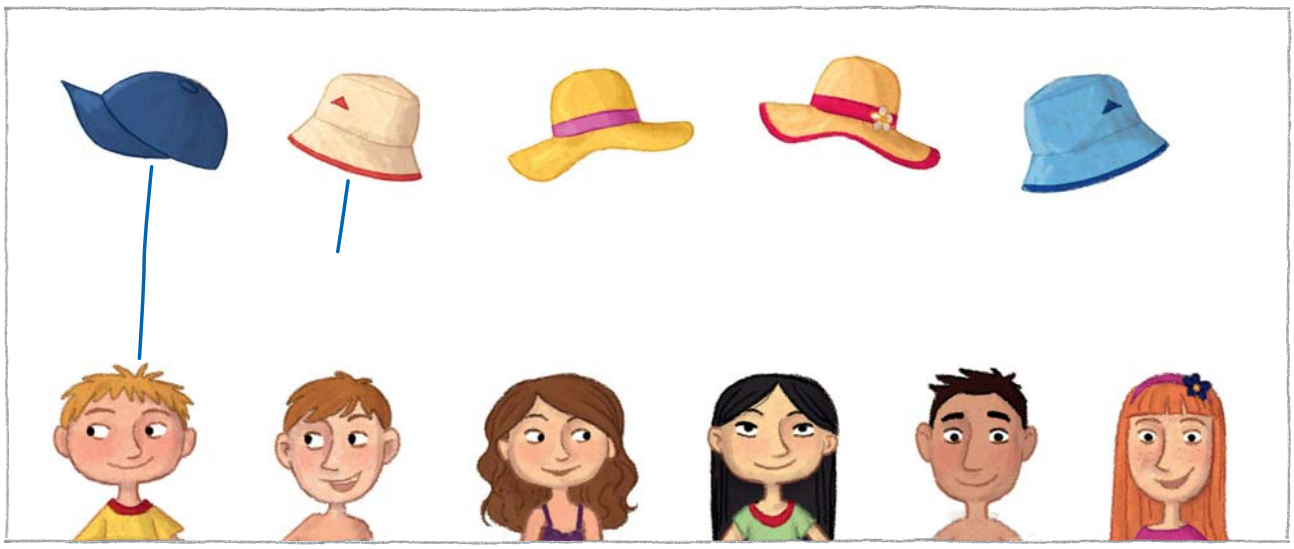

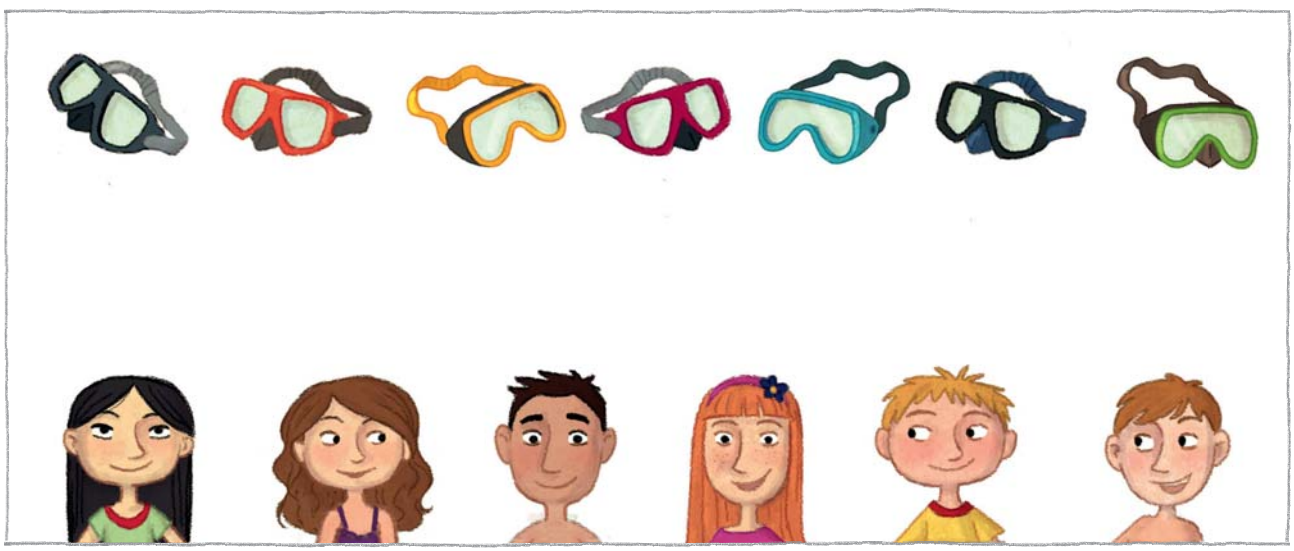

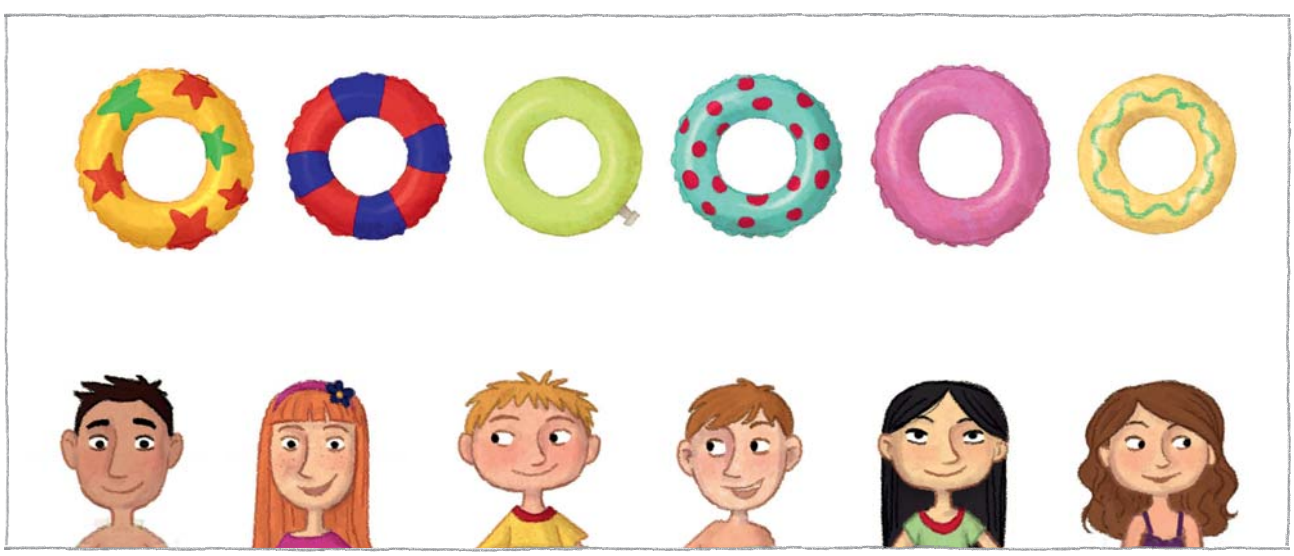

Mehr, weniger oder gleich viele? Verbinde.

Leseprobe „Das Übungsheft Basiswissen Mathematik 1“ · Bestell-Nr. 1504-52 · © Mildenberger Verlag

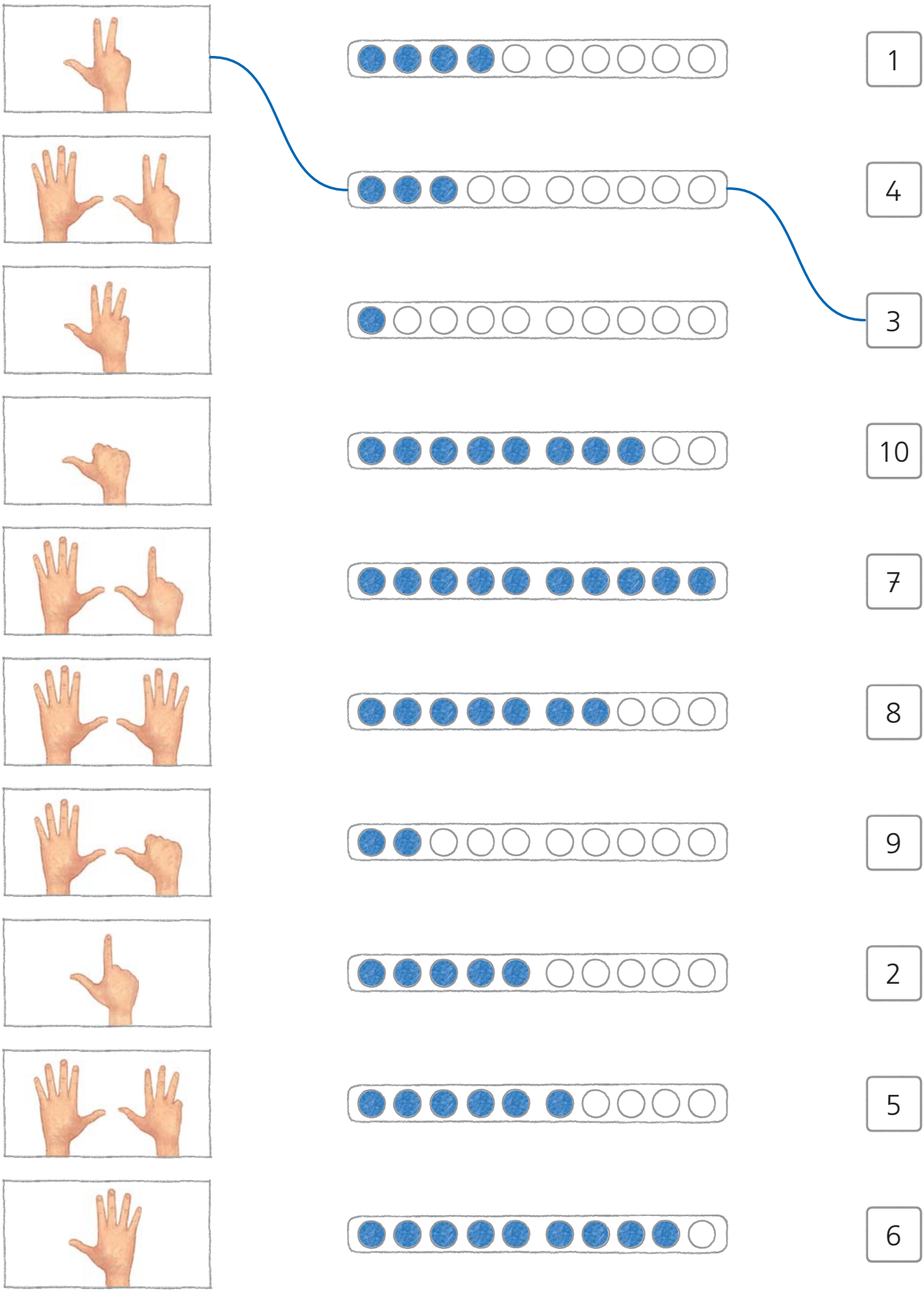

Verbinde.

Leseprobe „Das Übungsheft Basiswissen Mathematik 1“ · Bestell-Nr. 1504-52 · © Mildenberger Verlag

1 Wirf 4 Plättchen. Lege sie in das Zerlegungshaus. Schreibe die Zerlegung auf.

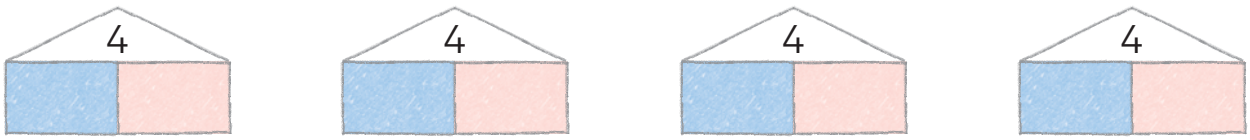

2 Lege die Plättchen in das Zerlegungshaus. Schreibe die Zerlegung auf.

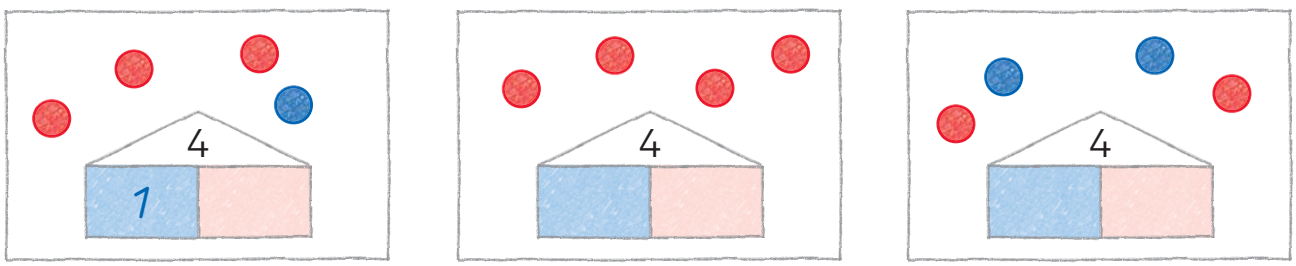

3 Lege nach und ergänze.

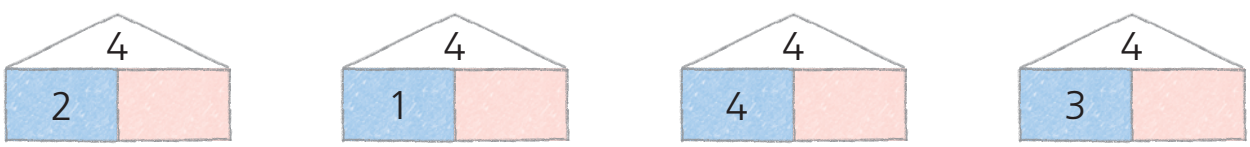

4 Finde alle Zerlegungen.

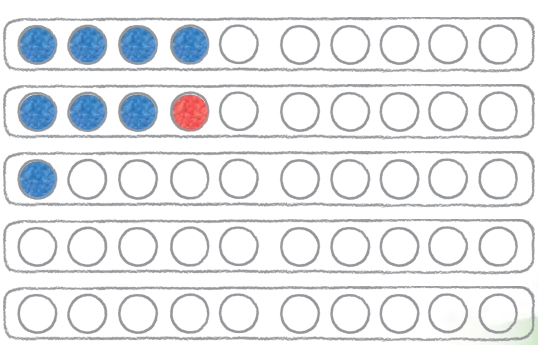

4	
4	0
3	
2	
1	
0	

4	
4	+
	+
	+
	+
	+

Leseprobe „Das Übungsheft Basiswissen Mathematik 1“ · Bestell-Nr. 1504-52 · © Mildenberger Verlag

1 Verbinde.

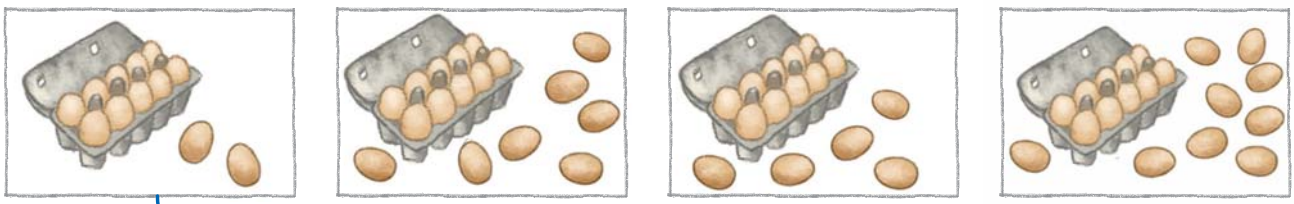

10 12 13 14 15 17 18 19

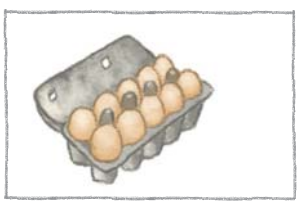
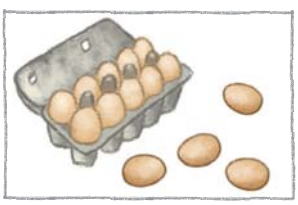
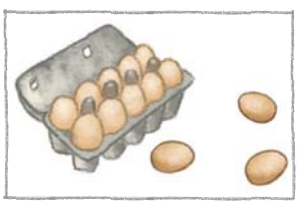
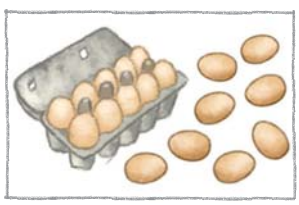

2 Schreibe die passende Zahl.

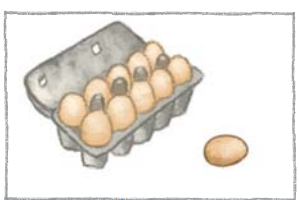
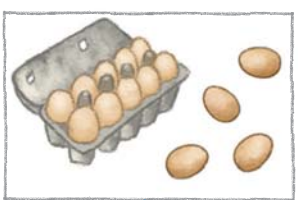
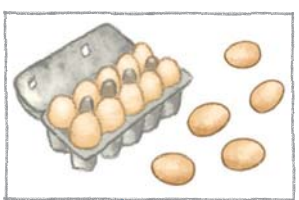
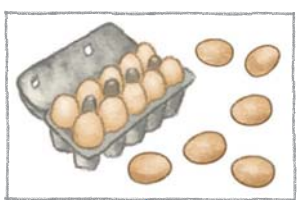

11 ☐ ☐ ☐ ☐ ☐ ☐ ☐

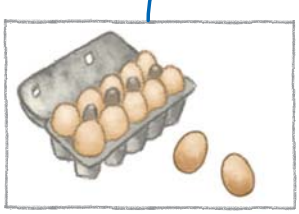
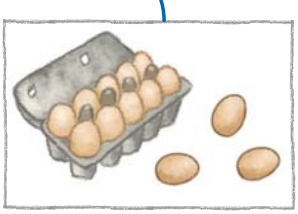
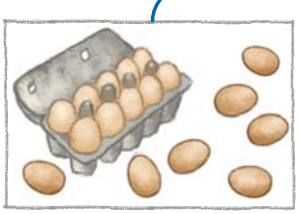
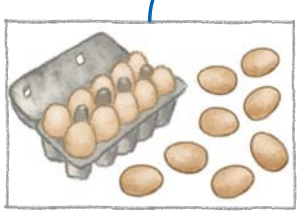

Leseprobe „Das Übungsheft Basiswissen Mathematik 1“ · Bestell-Nr. 1504-52 · © Mildenberger Verlag

Lege und rechne.

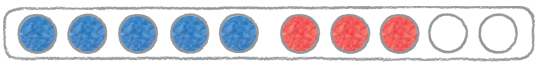

5 + 3 = ☐

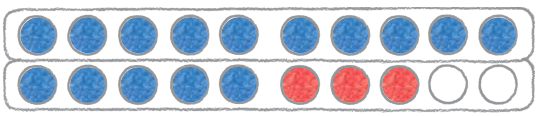

15 + 3 = ☐

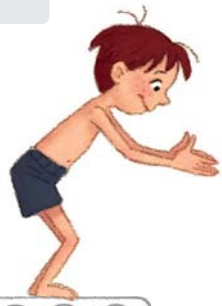

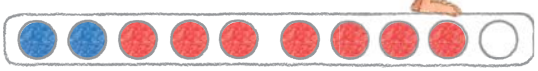

☐ + ☐ = ☐

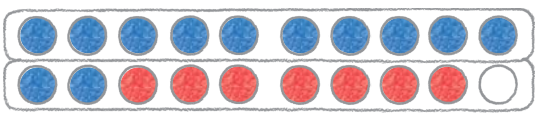

☐ + ☐ = ☐

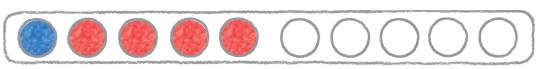

☐ + ☐ = ☐

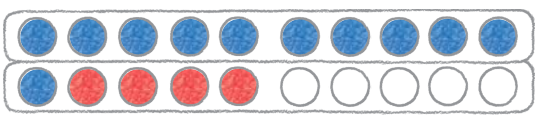

☐ + ☐ = ☐

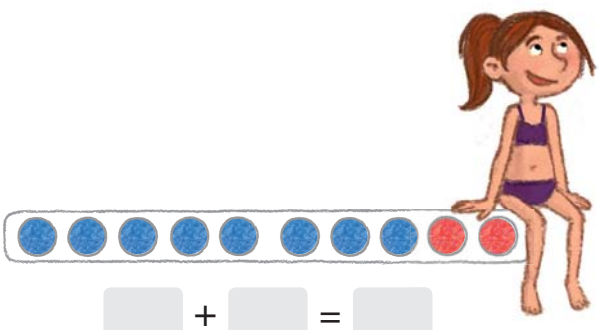

☐ + ☐ = ☐

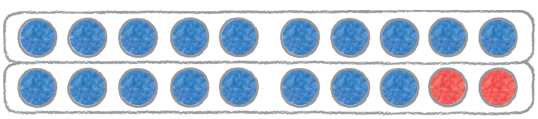

☐ + ☐ = ☐

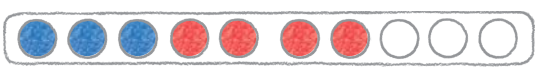

☐ + ☐ = ☐

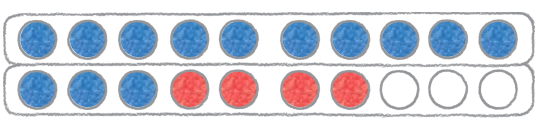

☐ + ☐ = ☐

Leseprobe „Das Übungsheft Basiswissen Mathematik 1“ · Bestell-Nr. 1504-52 · © Mildenberger Verlag